Grade 1 - DAY 1.

Cut on dotted line

- ***Who*** is watching the children?
- ***What*** are these children sitting on?
- ***Where*** are these children going?
- ***When*** would a child go sledding?

1 4
2 3

Sledding

- ***Why*** are these children wearing helmets?
- ***How*** many children fit on this sled?

©1999 Super Duper® Publications • 1-800-277-8737
Visit us on the Web! www.superduperinc.com

Grade 1 - Only 1

SUBTRACTION COOKIES

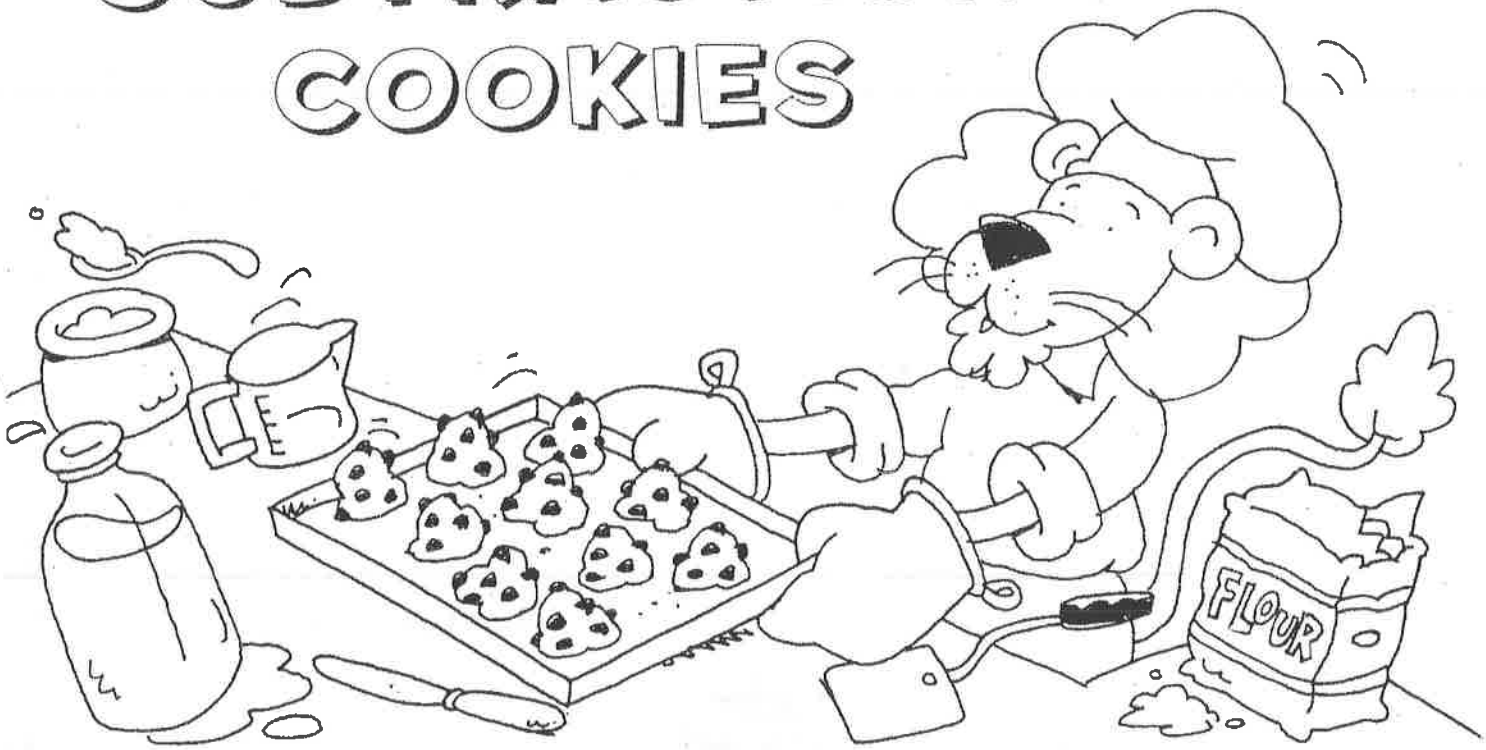

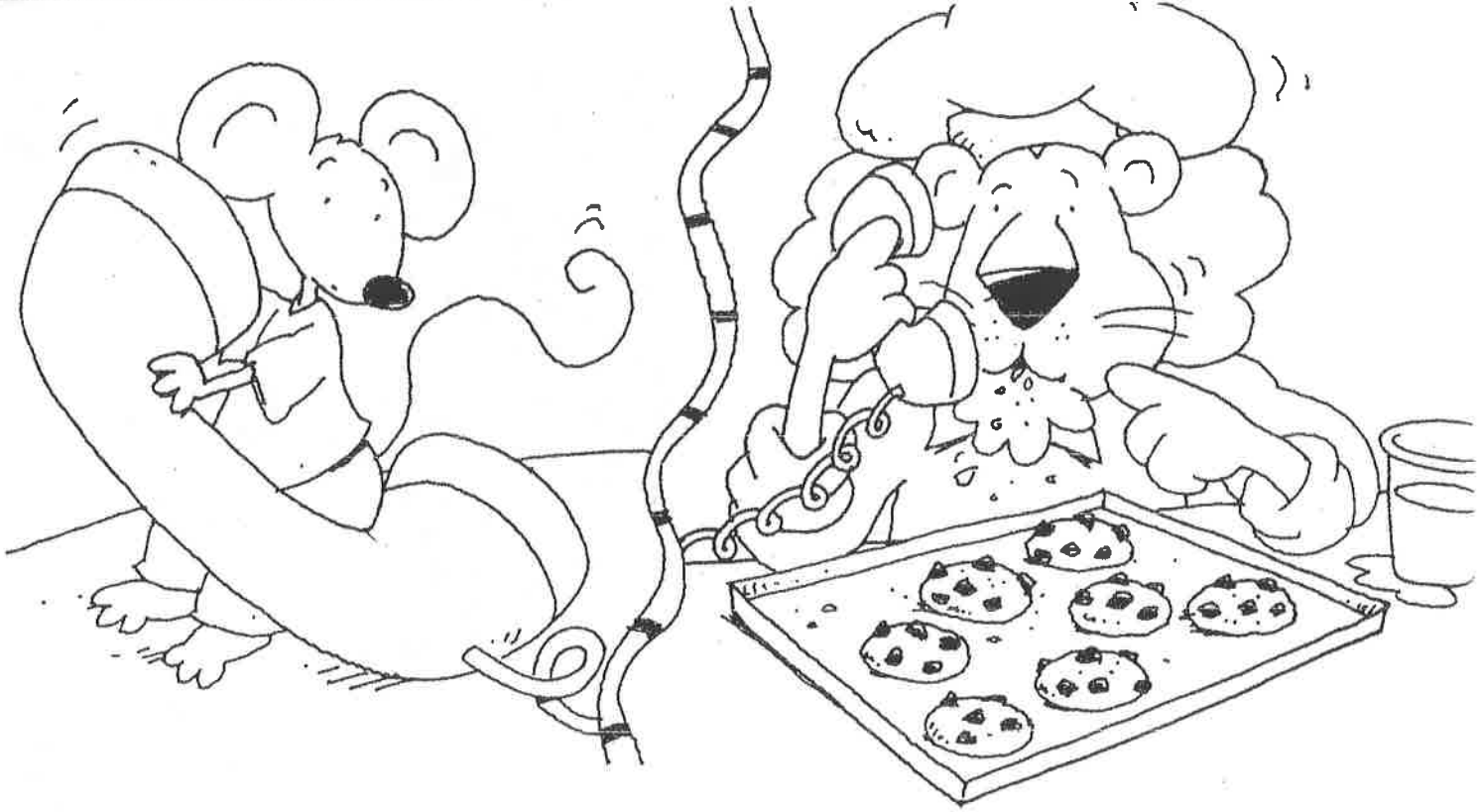

Mouse asked, "Did you bake 10 cookies?"
"Yes, I did!" Lion said. "But I ate 3."

Scholastic • 15 Easy & Irresistible Math Mini-Books

Grade 1 - DAY 1

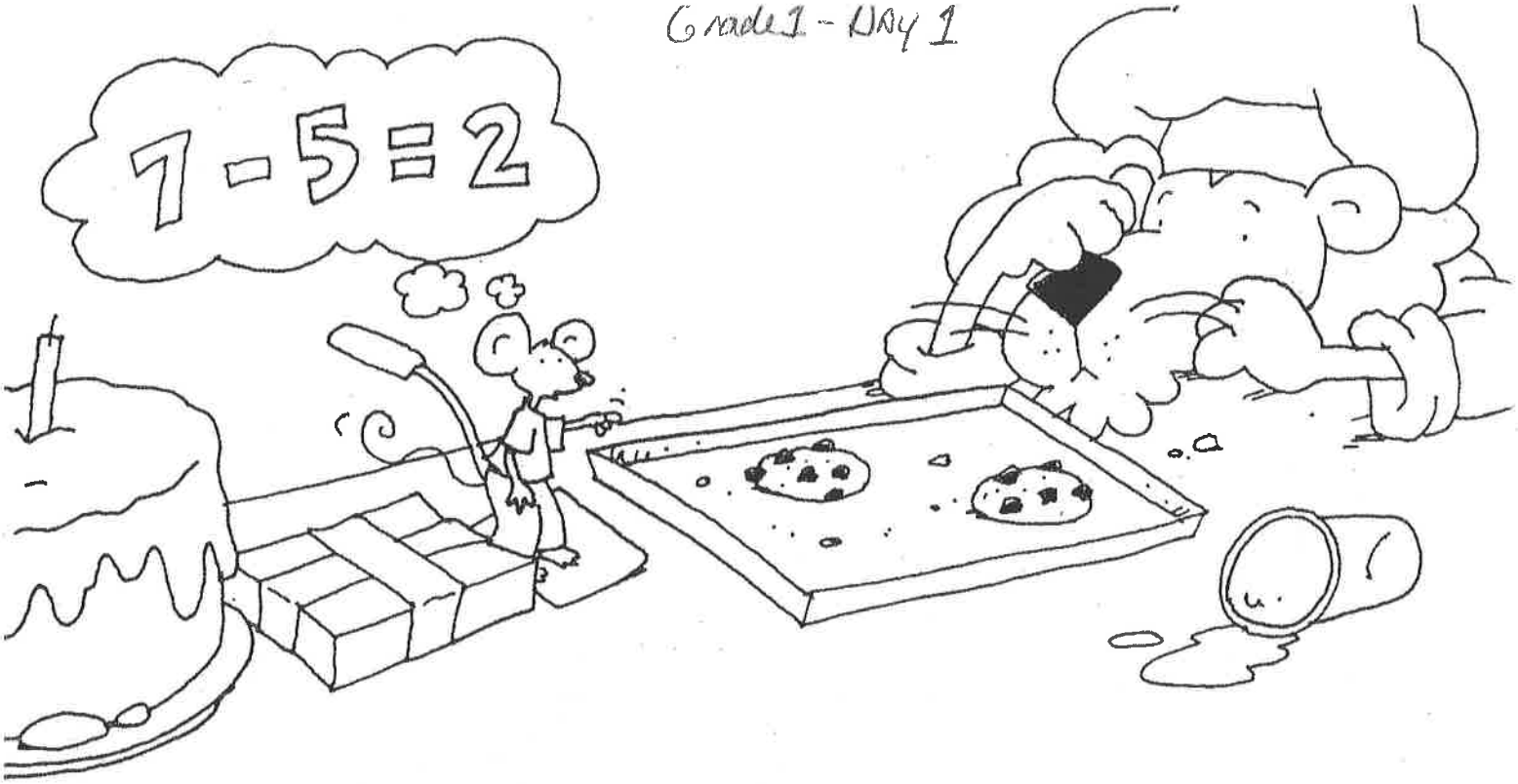

"Two cookies are not enough for Bird's party," Lion said.

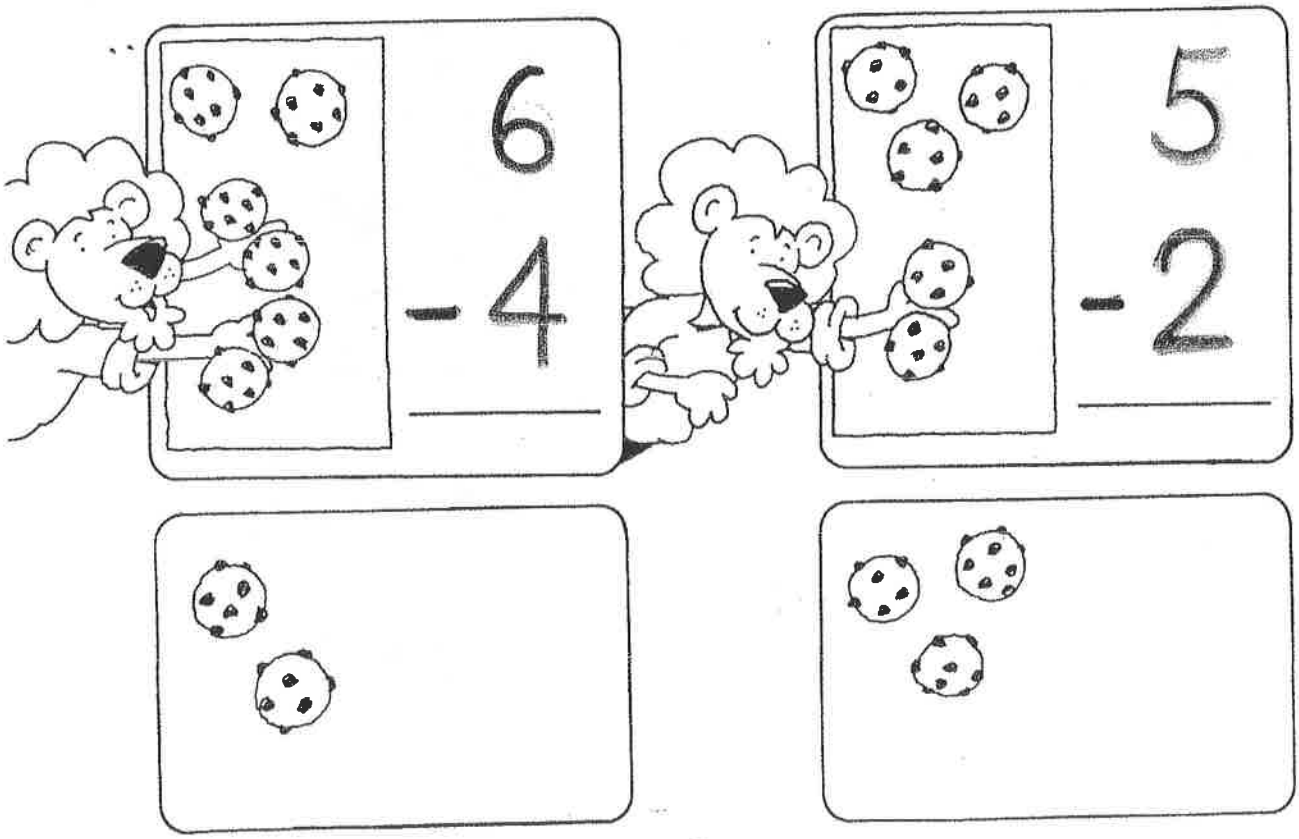

Subtract. Write the answers.

SUBTRACTION COOKIES

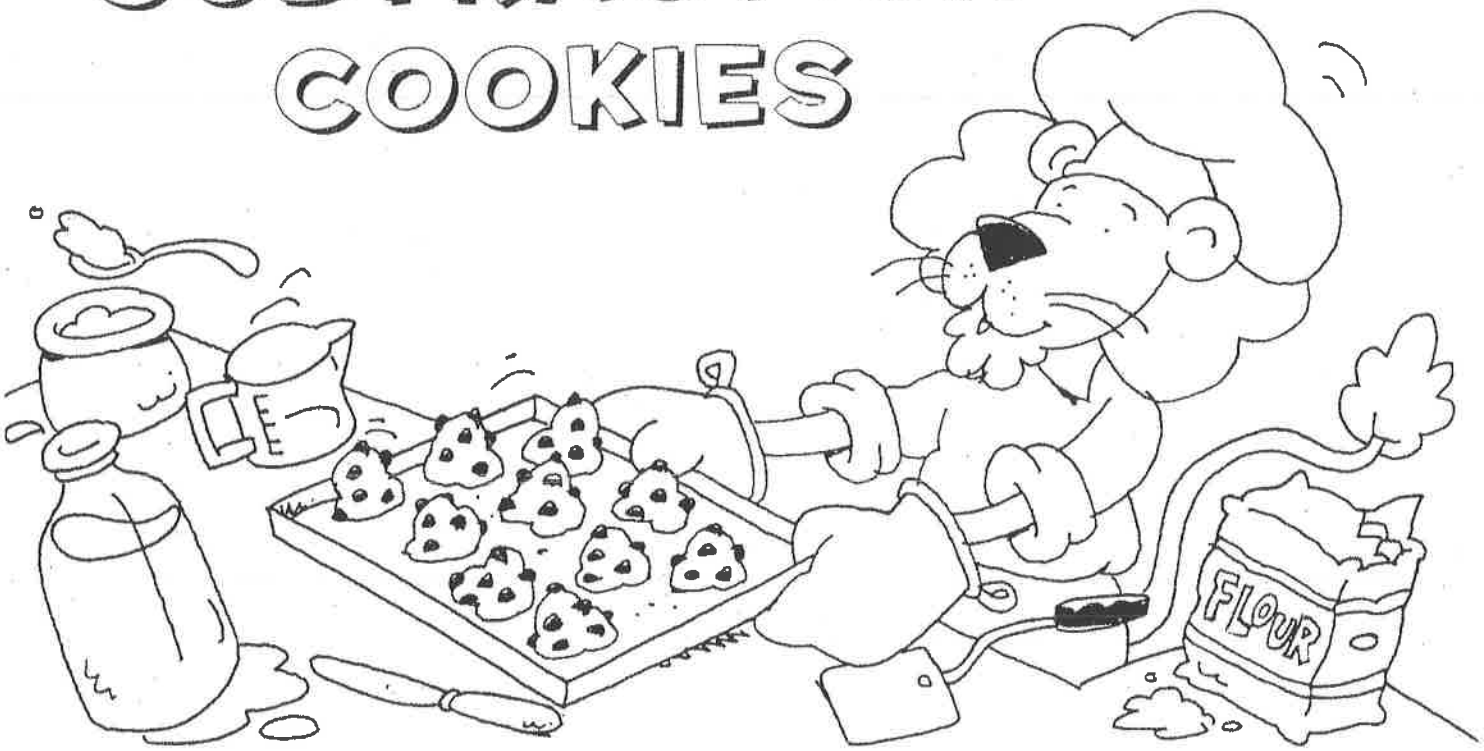

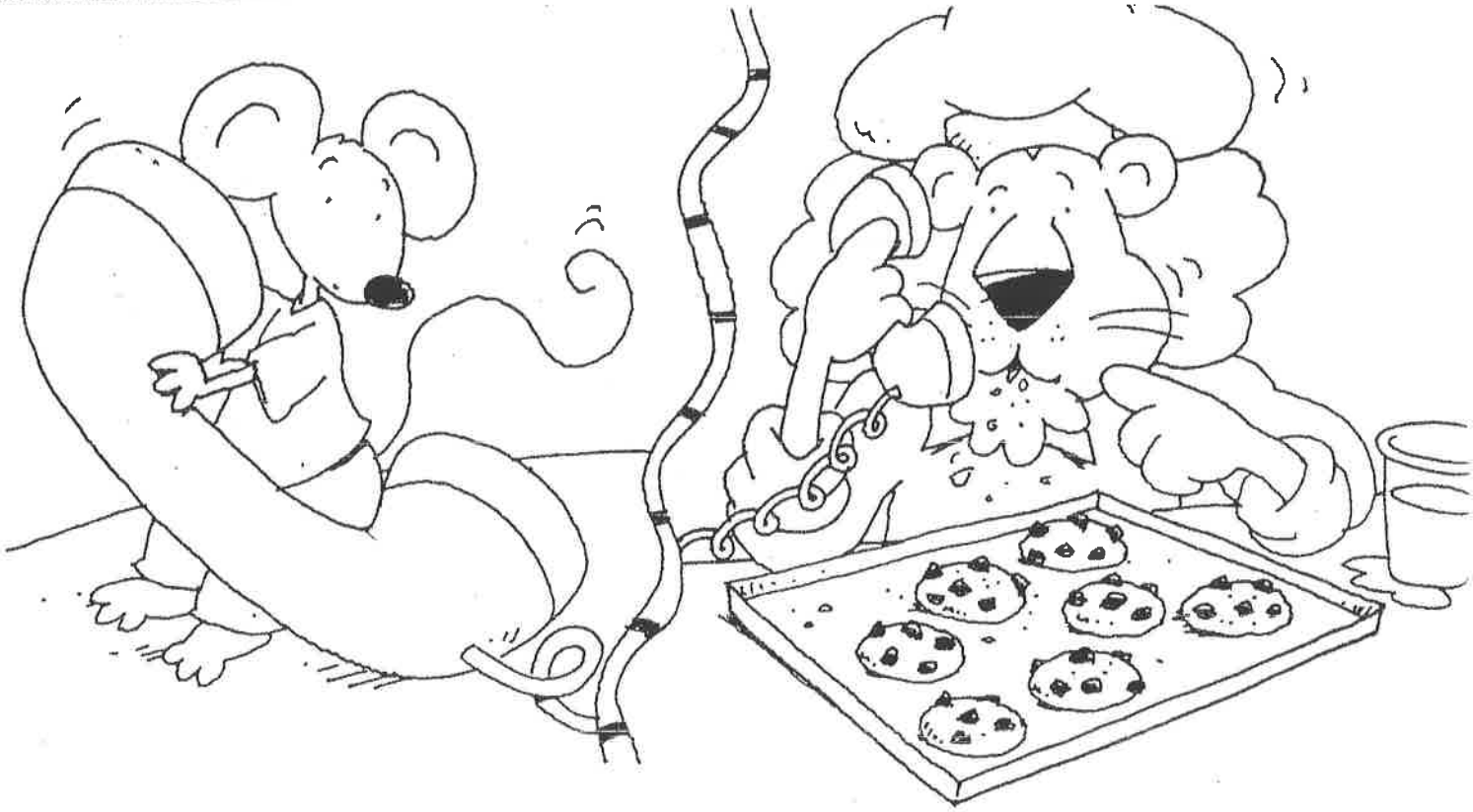

Mouse asked, "Did you bake 10 cookies?"
"Yes, I did!" Lion said. "But I ate 3."

© Scholastic • 10 Easy & Irresistible Math Mini-Books

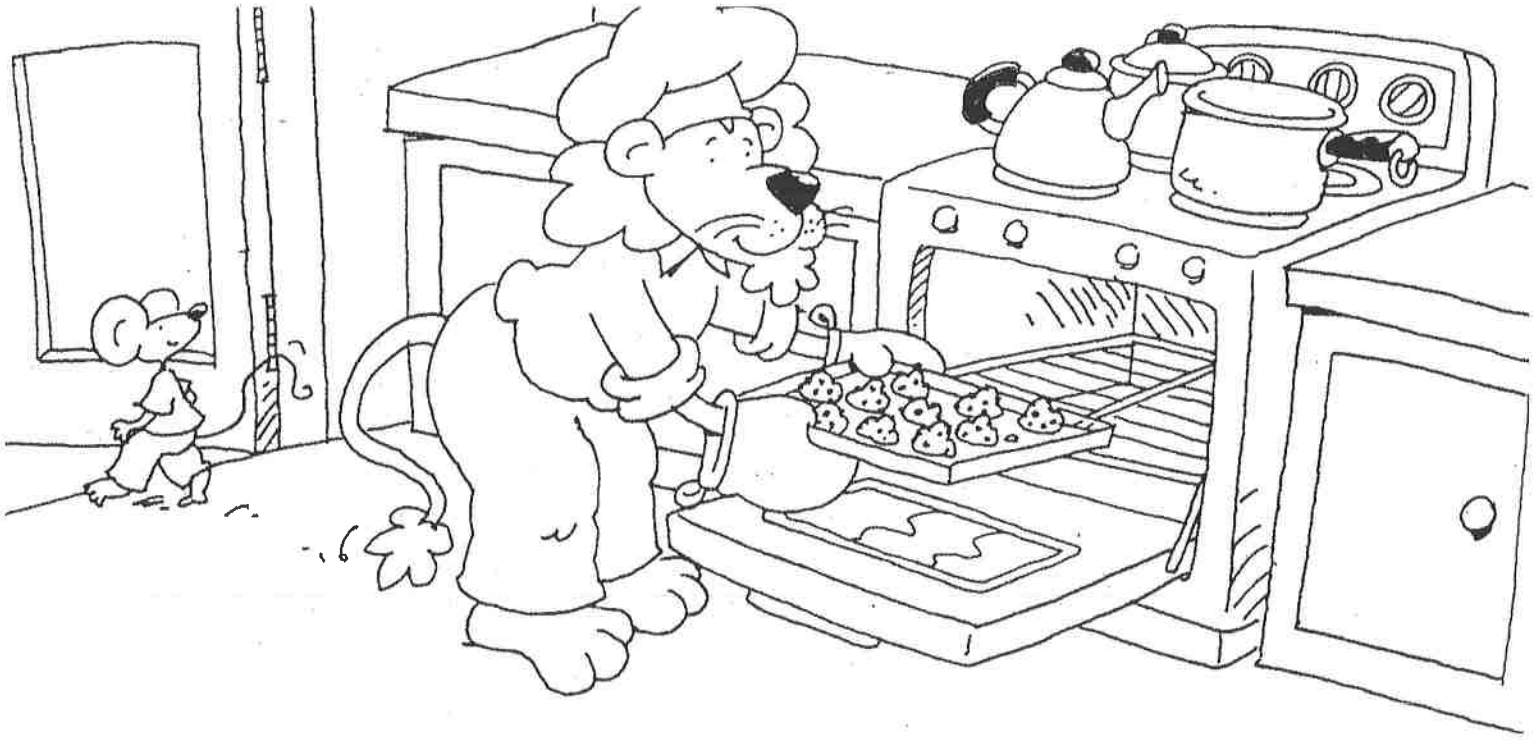

"Today is Bird's birthday," Mouse said. "I will bake a cake for the party."
Lion said, "I will bake 10 cookies."

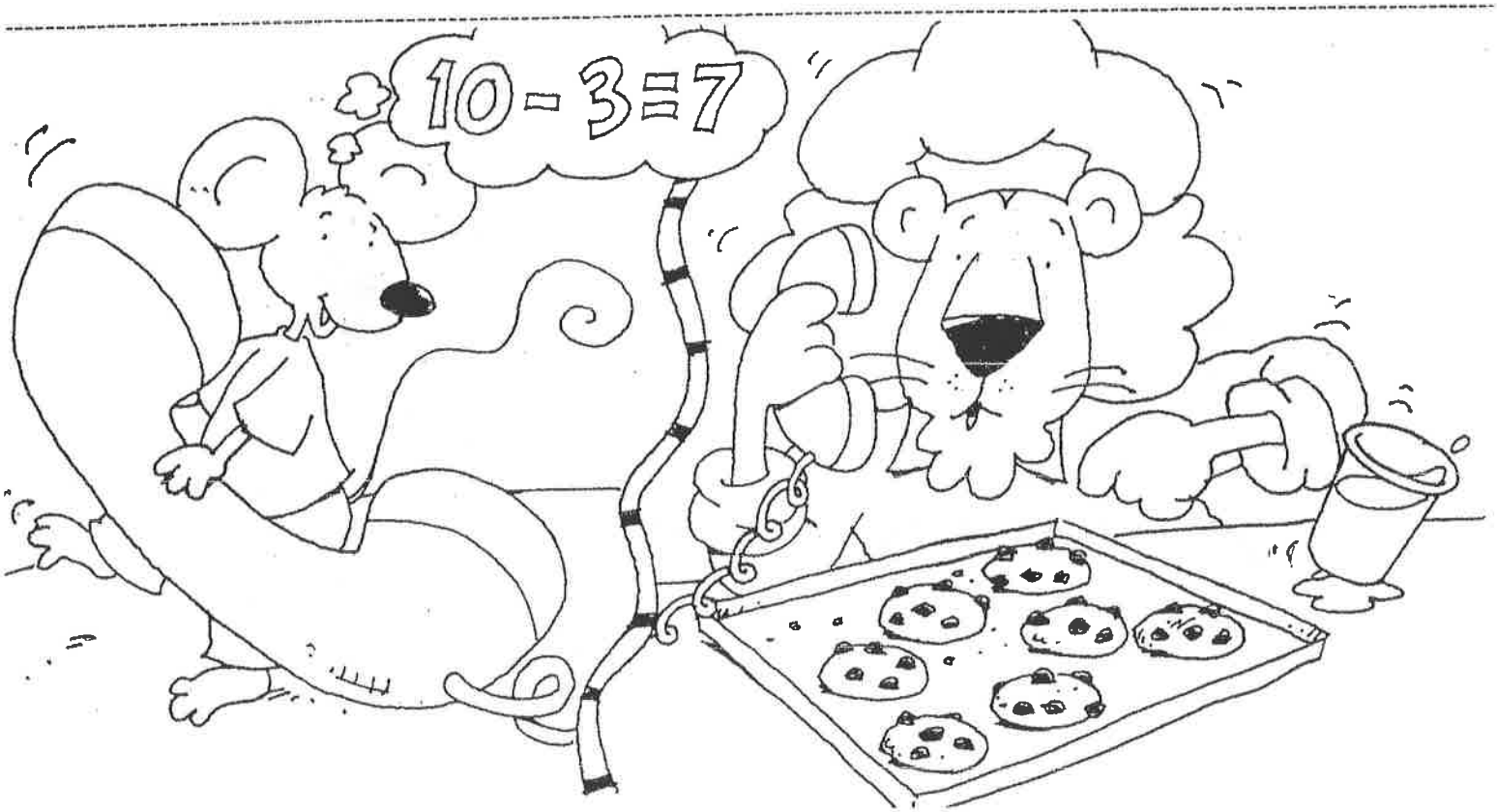

"I think 7 cookies are enough for the party," Mouse said.
"Do not eat any more!"

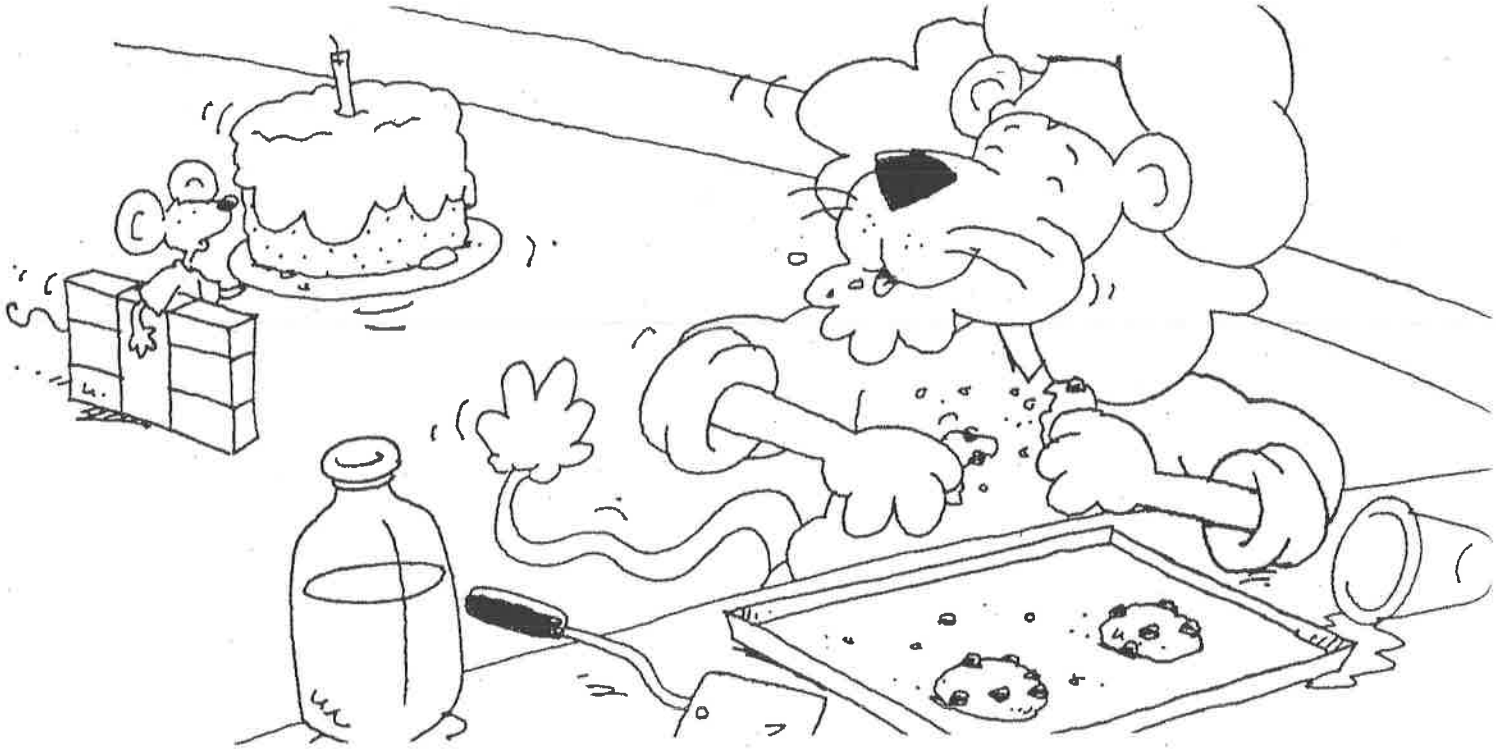

"What is that crunching noise?" asked Mouse.
"Did you eat more cookies?"
"I ate 5 more," Lion said. "I am a great cook!"

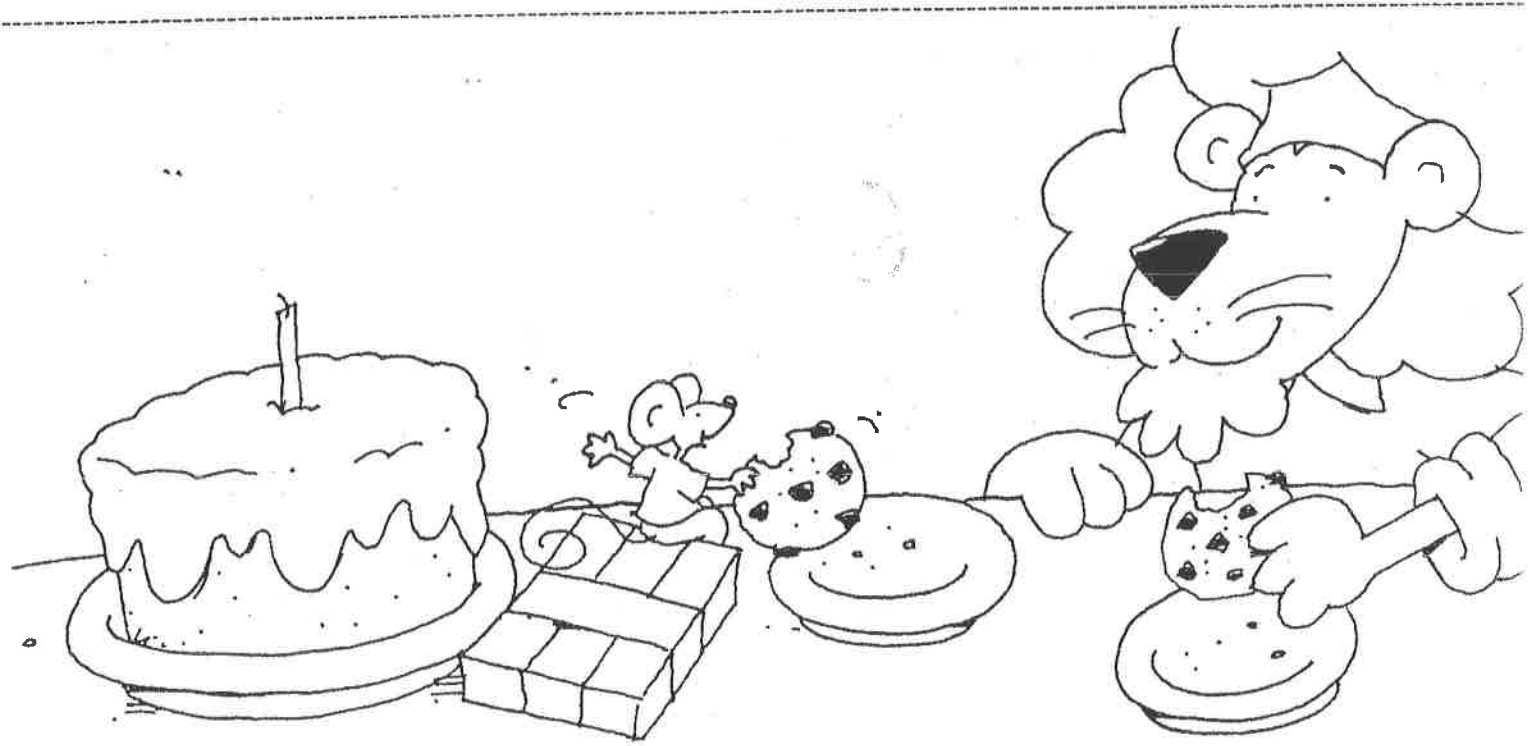

"That's okay," Mouse said. "I have enough cake for everyone."
"Hooray!" said Lion. "And I have enough cookies for 2 friends!"

Grade 1 - RNY 1

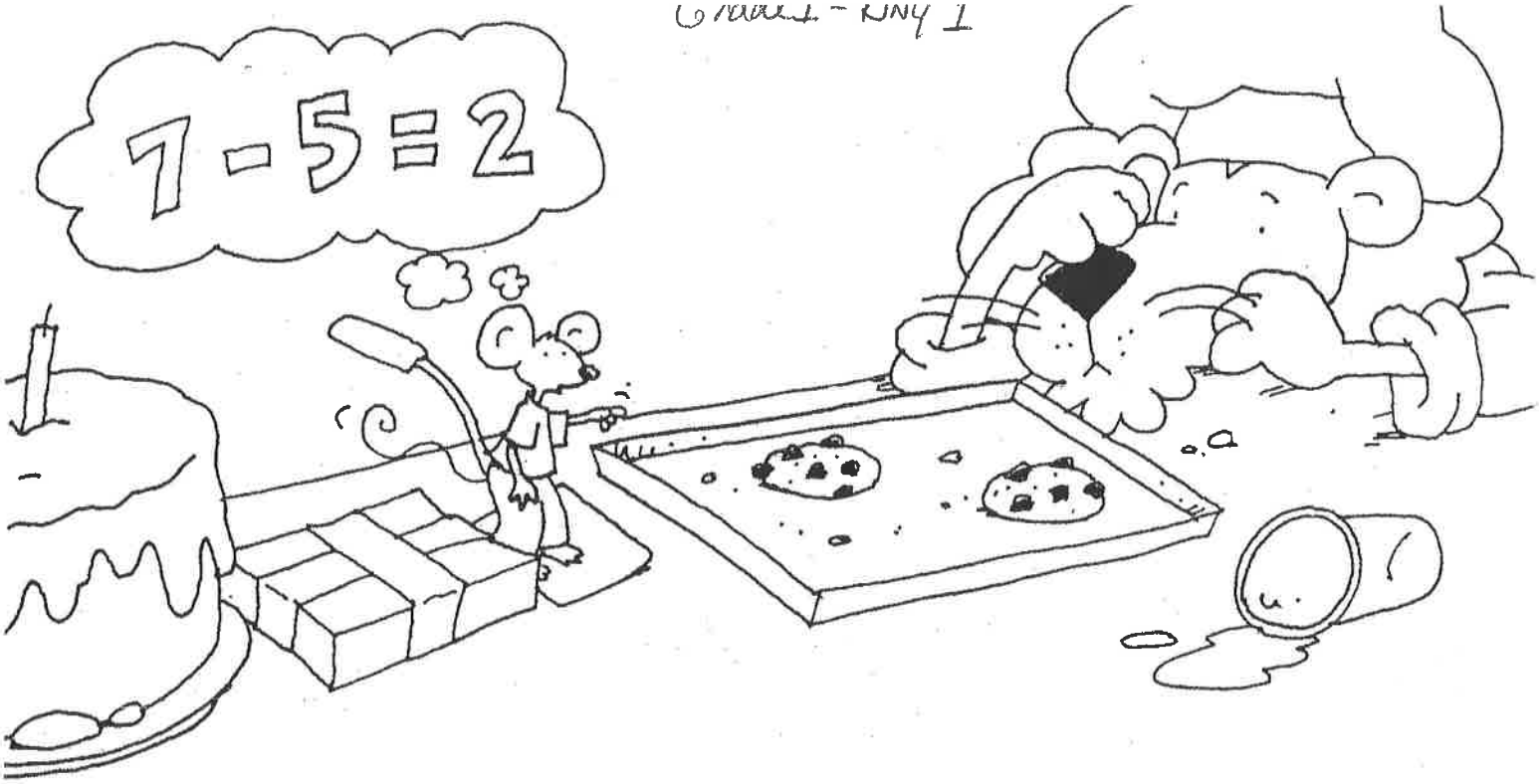

"Two cookies are not enough for Bird's party," Lion said.

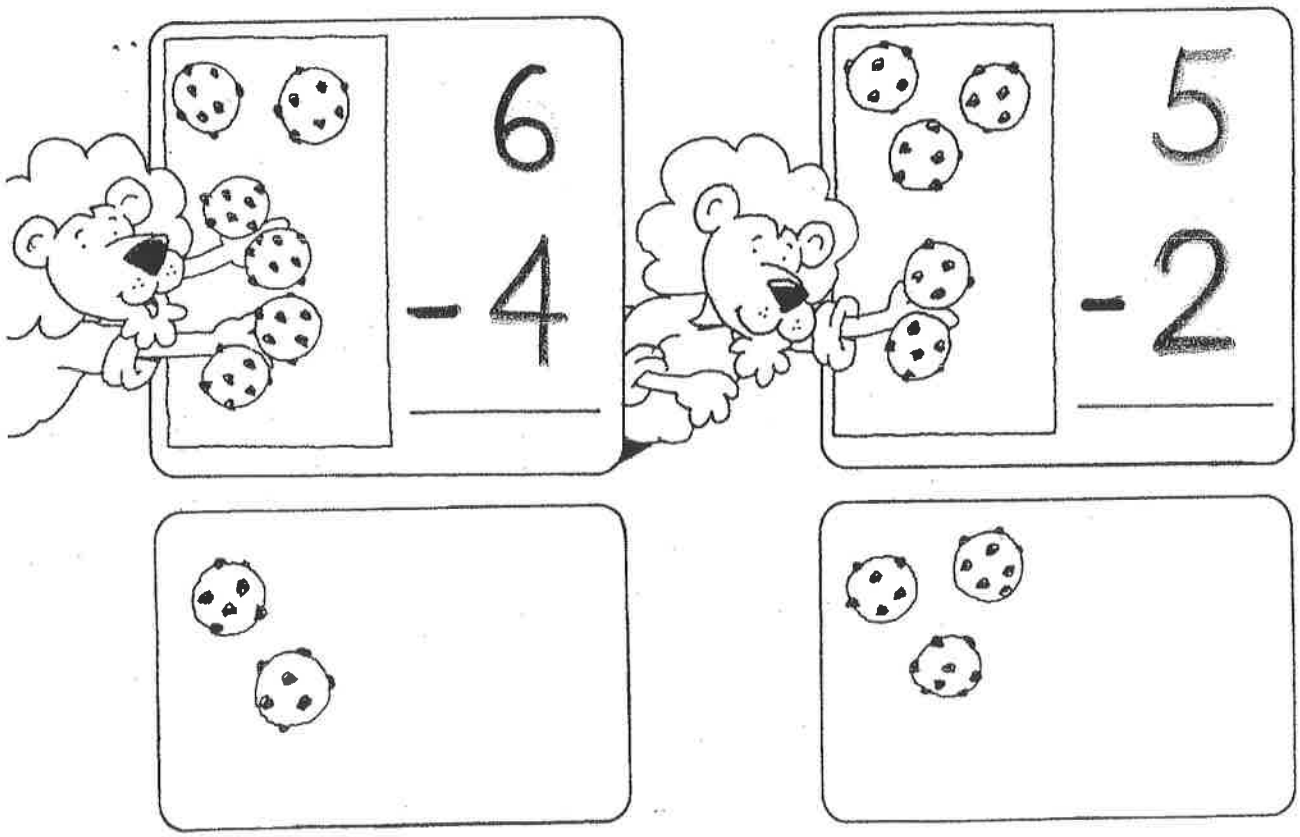

Subtract. Write the answers.

Grade 1 Only 1

Score: _____

Date: _____

Name: _____

Math Fact Cafe™

© Copyright 2000-2011 Math Fact Cafe, LLC
All rights reserved.

2 + 9 =	1 + 4 =	6 + 1 =	5 + 6 =	7 + 7 =
8 + 9 =	6 + 5 =	8 + 7 =	3 + 7 =	1 + 7 =
9 + 1 =	6 + 2 =	5 + 4 =	7 + 8 =	1 + 2 =
3 + 4 =	9 + 6 =	0 + 4 =	9 + 7 =	3 + 4 =
9 + 5 =	9 + 8 =	1 + 1 =	6 + 0 =	2 + 0 =